Name:_____

Math Lab #5 Lego Factors

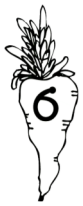

Use Legos to model the factors of 6. Draw your model on the Lego base plate. Write the factor pairs on the lines below.

_____

_____

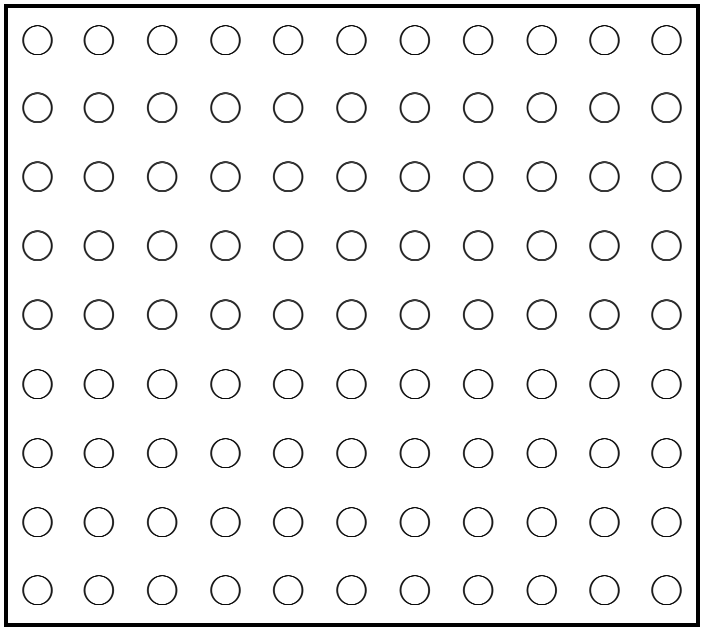

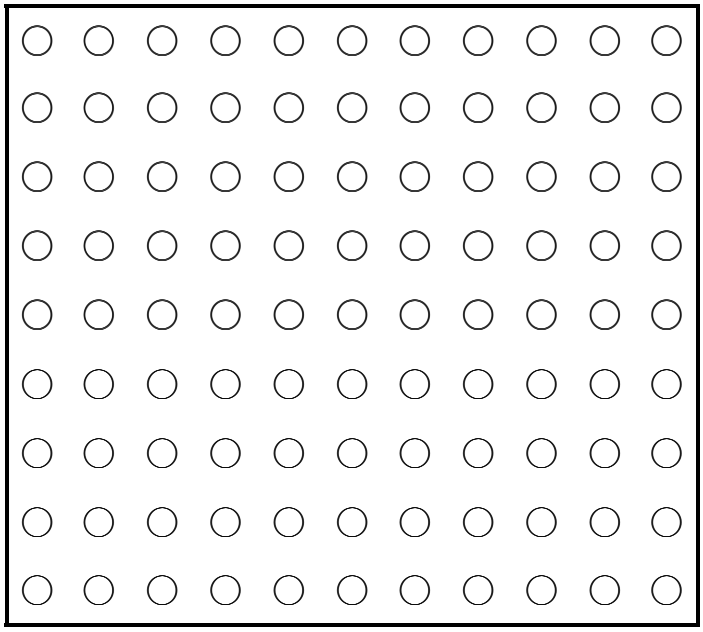

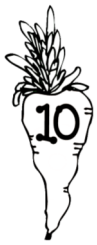

Use Legos to model the factors of 10. Draw your model on the Lego base plate. Write the factor pairs on the lines below.

_____

_____

Clip art/fonts used with permission from DJ Inkers djinkers.com

© www.theteachersguide.com

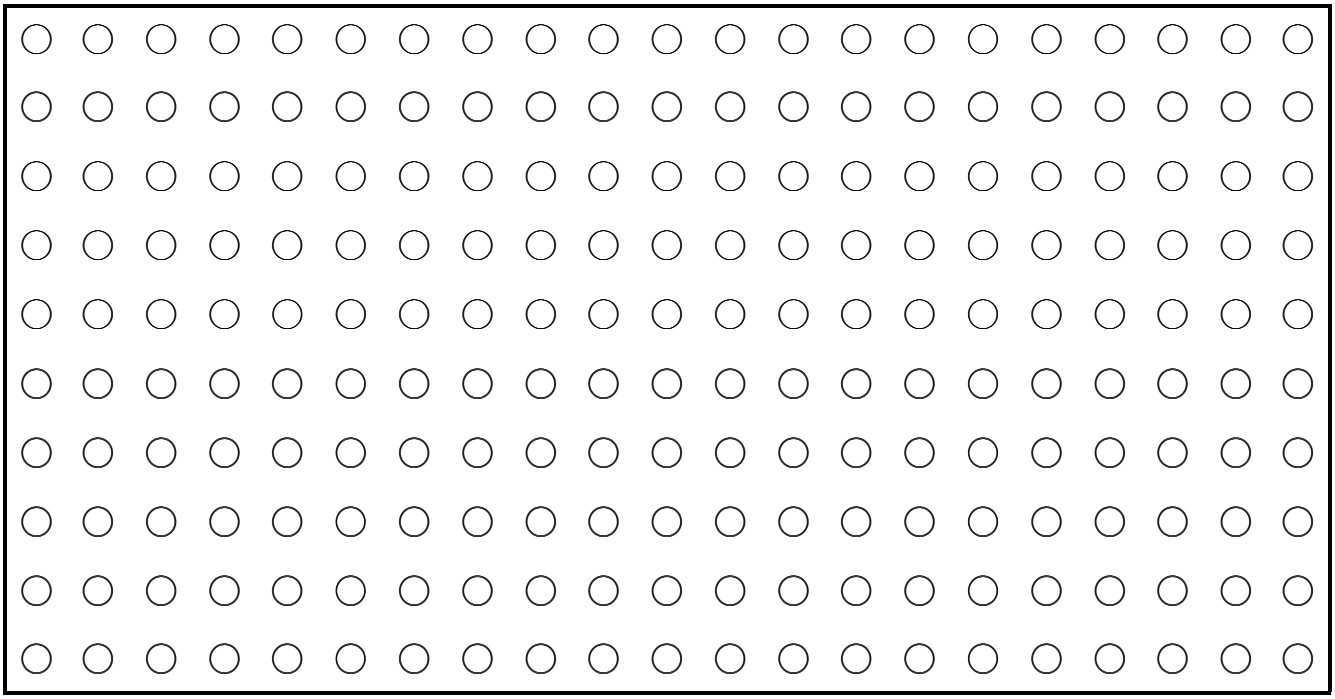

Use Legos to model the factors of 16. Draw your model on the Lego base plate. Write the factor pairs on the lines below.

_____

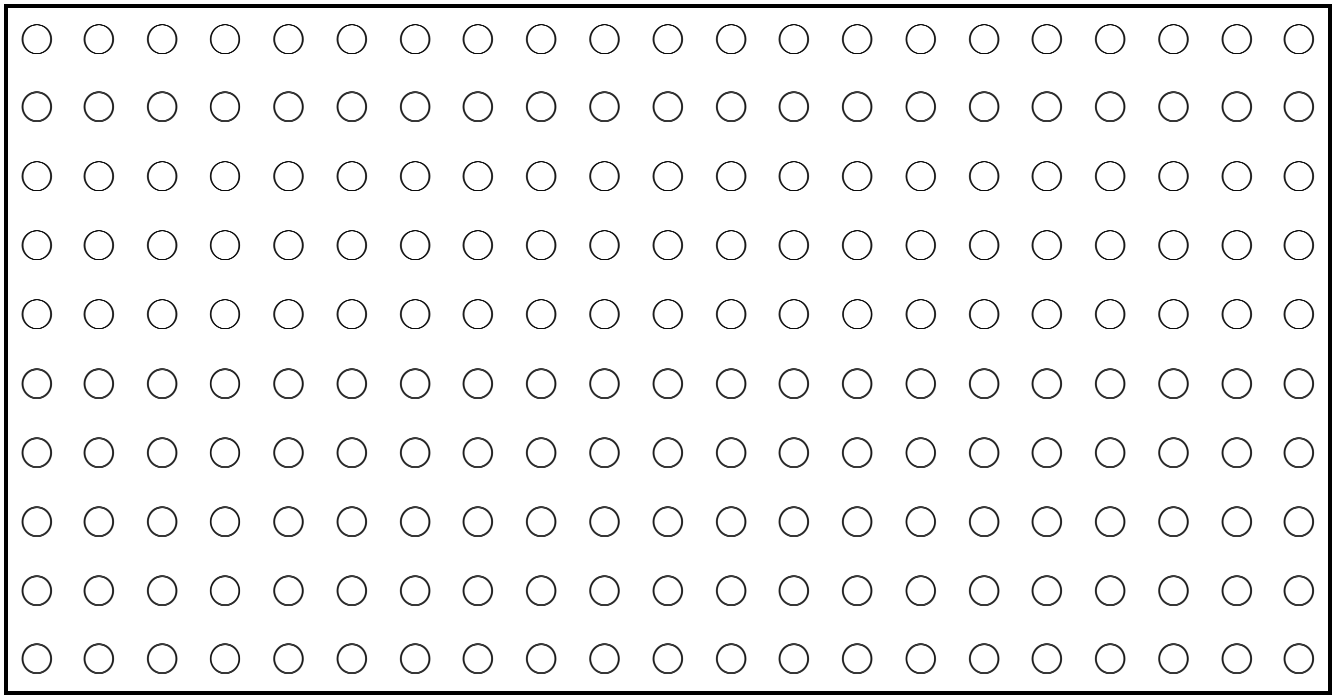

Use Legos to model the factors of 21. Draw your model on the Lego base plate. Write the factor pairs on the lines below.

_____

© www.theteachersguide.com

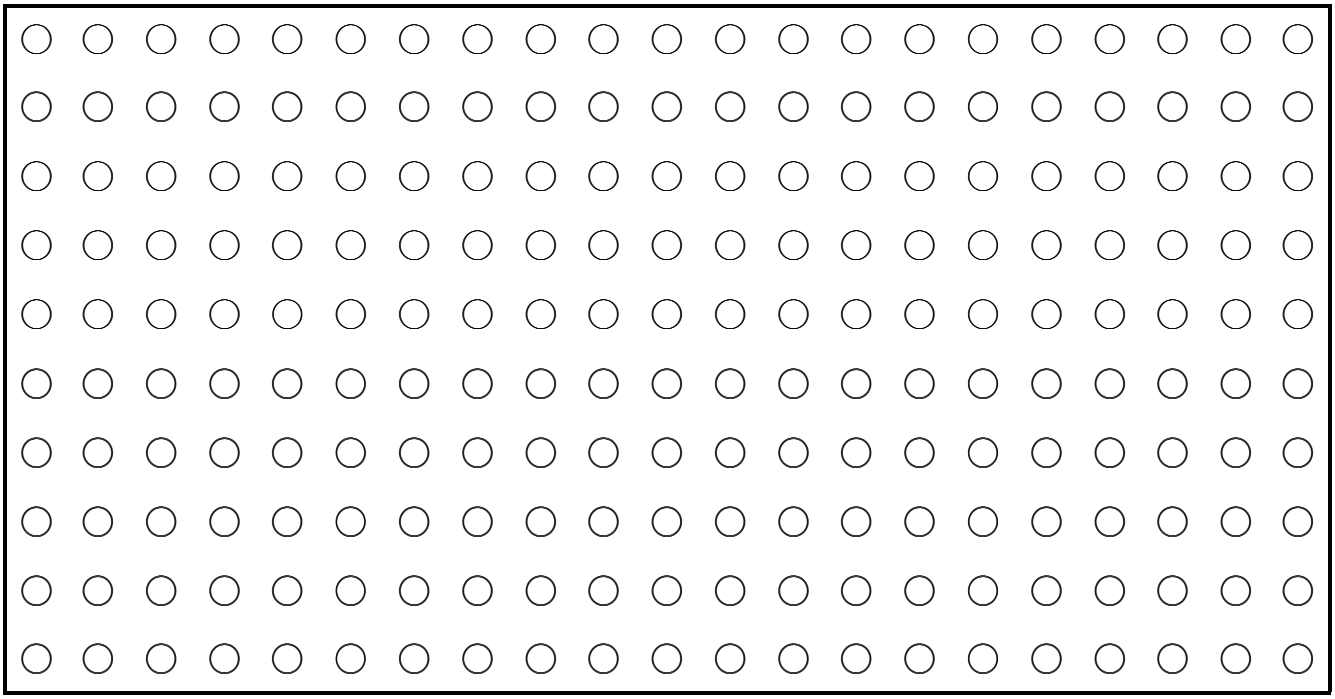

Use Legos to model the factors of ___. Draw your model on the Lego base plate. Write the factor pairs on the lines below.

_____

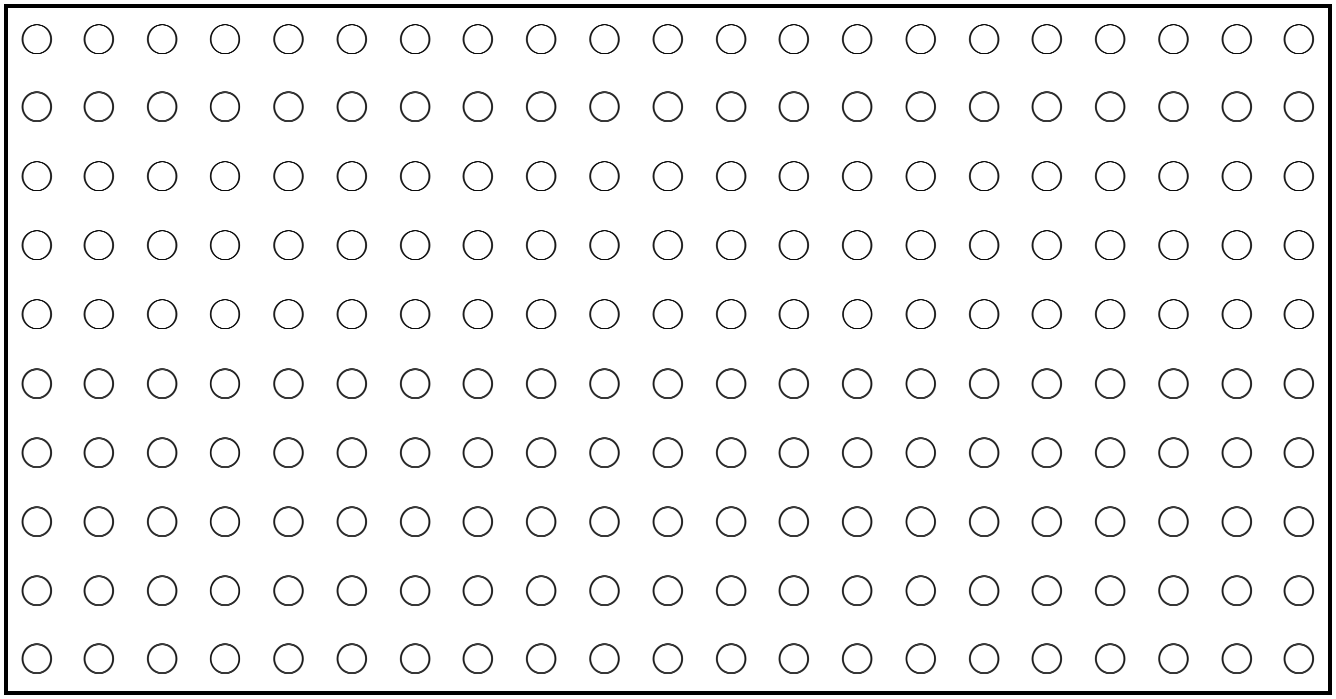

Use Legos to model the factors of ___. Draw your model on the Lego base plate. Write the factor pairs on the lines below.

_____

© www.theteachersguide.com