Name:_____

# Area

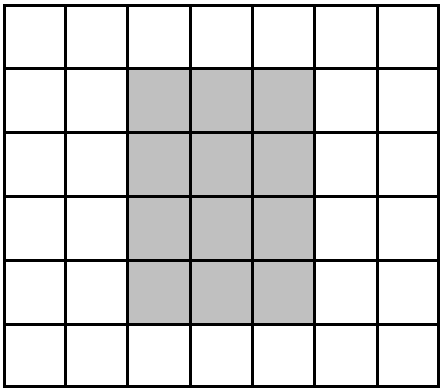

**Directions:** Count unit squares to find the area of the shape.

Area of shaded portion = _____ square units

Area of shaded portion = _____ square units

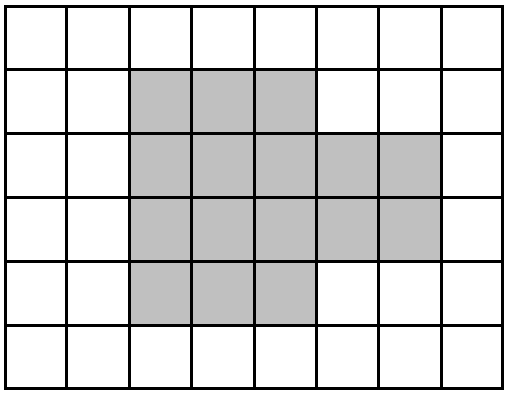

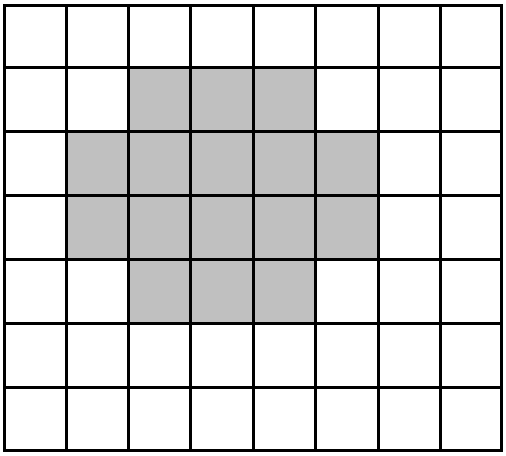

Area of shaded portion = _____ square units

Clip art/fonts used with permission from DJ Inkers djinkers.com

© www.theteachersguide.com

Name:_____

# Area

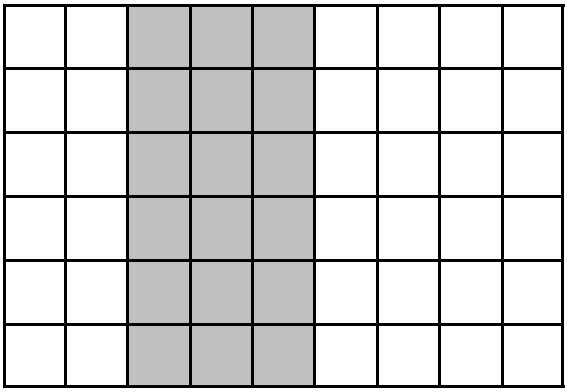

**Directions:** Count unit squares to find the area of the shaded shape.

Area of shaded portion = _____ square units

Area of shaded portion = _____ square units

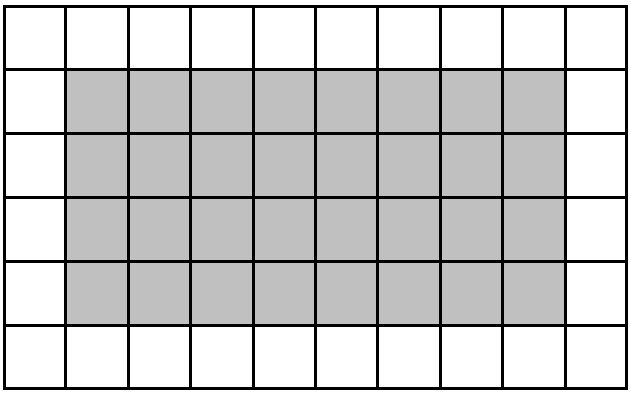

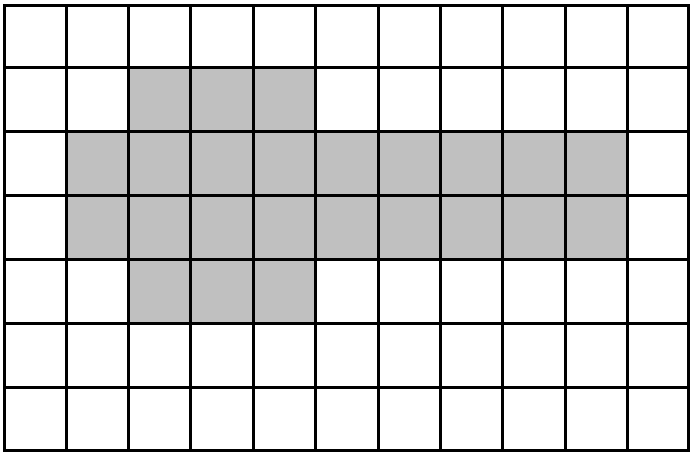

Area of shaded portion = _____ square units

Clip art/fonts used with permission from DJ Inkers djinkers.com

© www.theteachersguide.com